COUNT MY SEGMENTS!

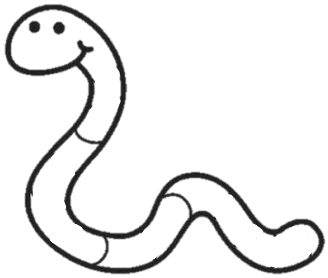

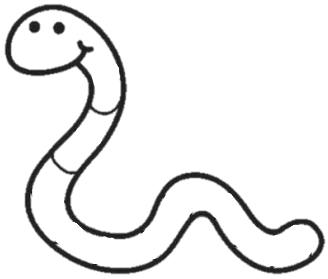

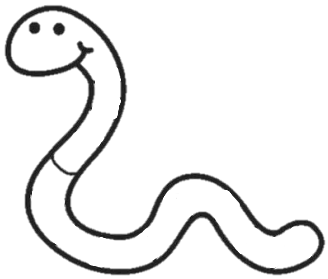

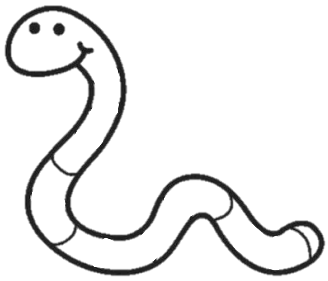

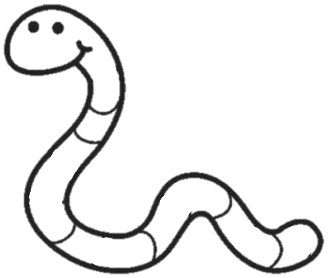

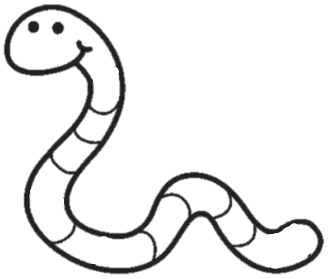

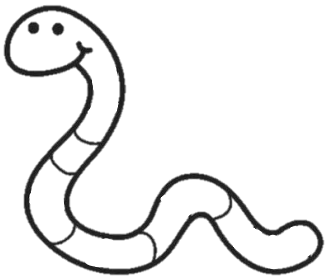

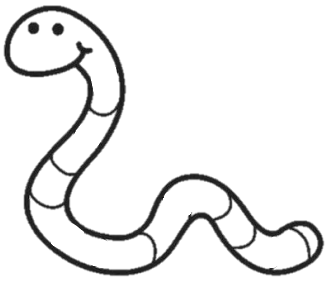

COUNT HOW MANY SEGMENTS EACH WORM HAS AND THEN WRITE THE CORRESPONDING NUMERAL

COUNT MY SEGMENTS!

COUNT HOW MANY SEGMENTS EACH WORM HAS AND THEN WRITE THE CORRESPONDING NUMERAL

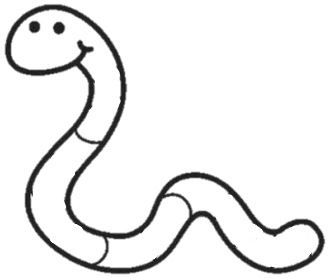

4

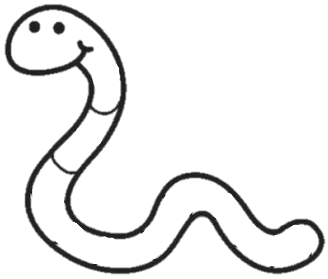

3

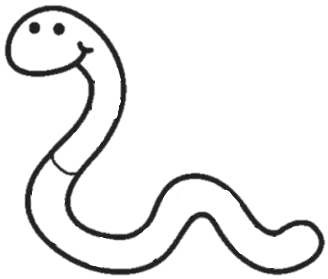

2

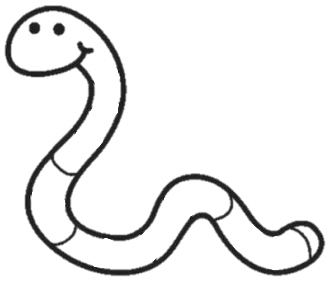

5

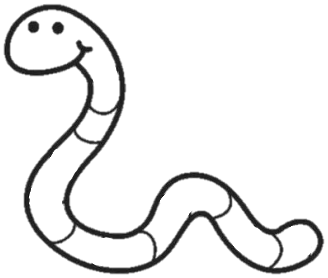

7

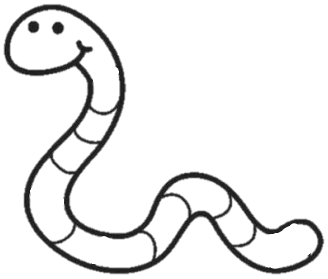

9

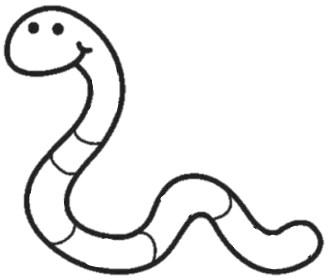

6

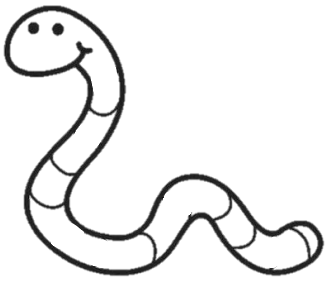

8